Recognising coins

1

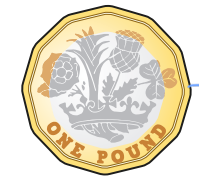

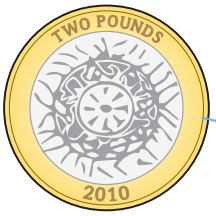

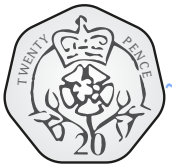

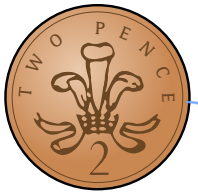

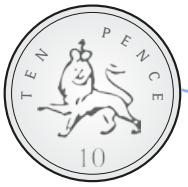

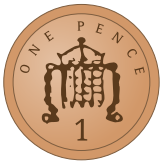

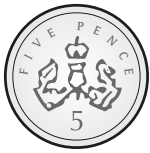

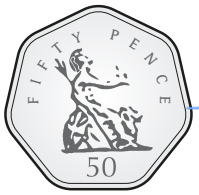

Match the coin to the amount.

20 pence
5 pence
10 pence
1 pound
1 pence
50 pence
2 pence
2 pounds

2

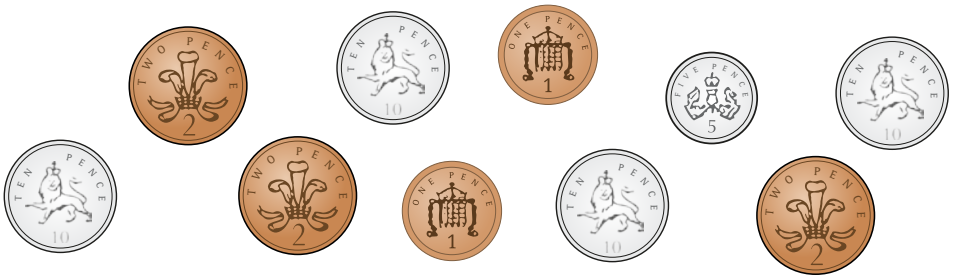

Here are some coins.

Complete the sentences.

There are [2] 1p coins.

There are [3] 2p coins.

There is [1] 5p coin.

There are [4] 10p coins.

There are [0] 20p coins.

3 Write < or > to compare the amounts.

a) 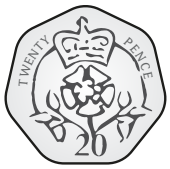 > 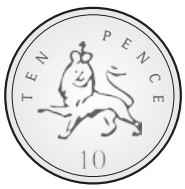

b) 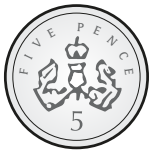 < 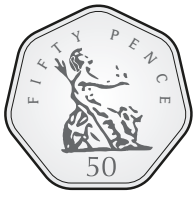

c) 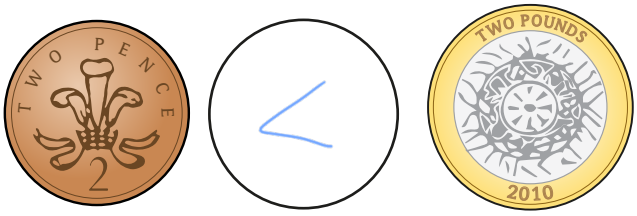

d) 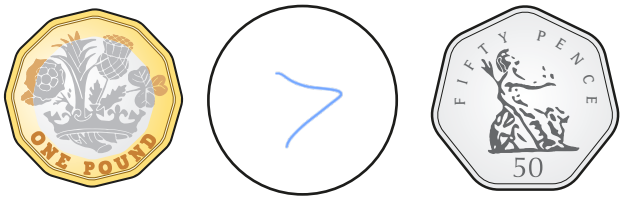

4

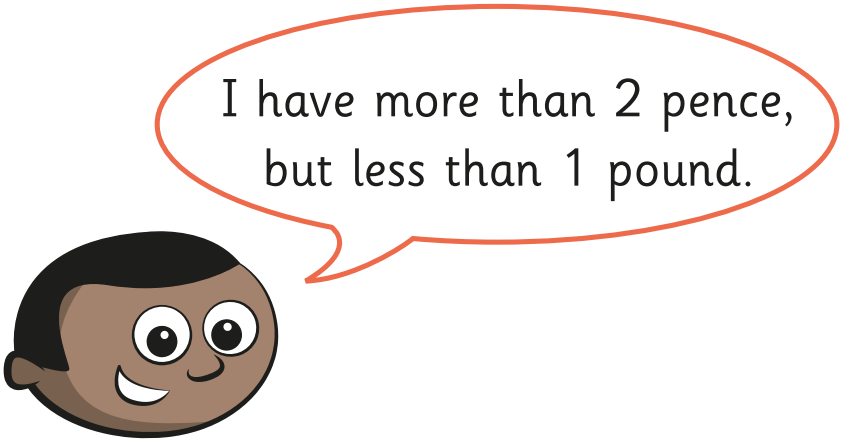

Mo has one coin in his hand.

Draw Mo's coin.

e.g. 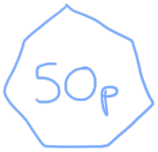

What is the value of Mo's coin? 50 p

Is there more than one answer?

© White Rose Maths 2020